WHAT`S THE TIME?

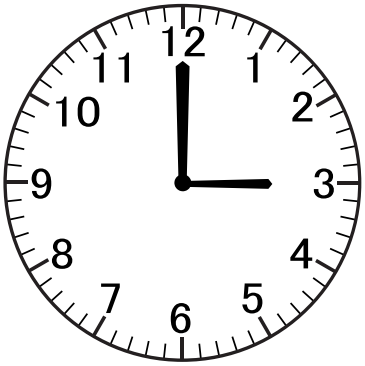

Write the time shown on the analog clocks:

:

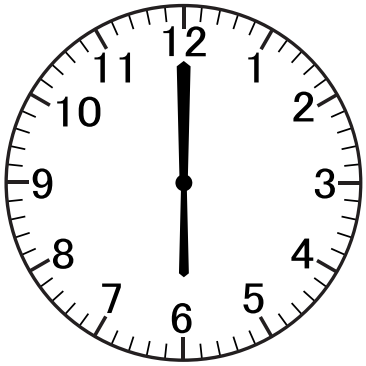

:

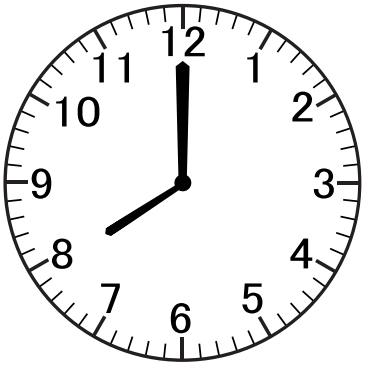

:

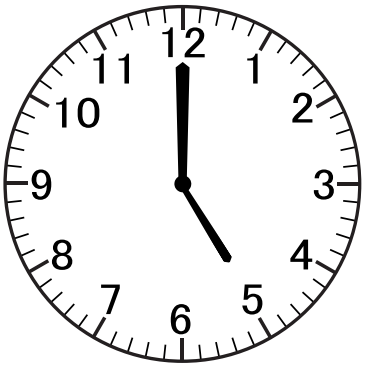

:

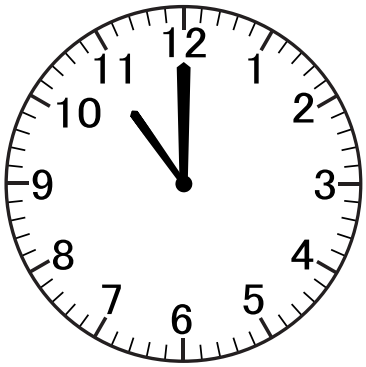

:

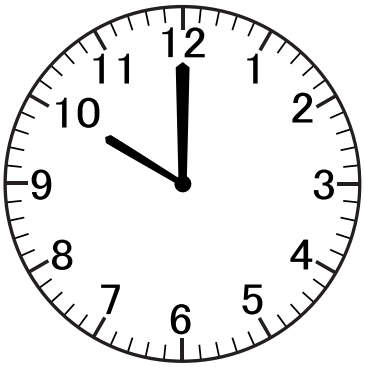

:

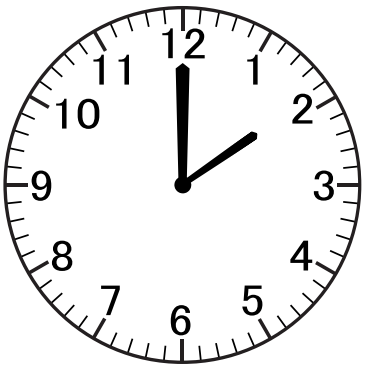

:

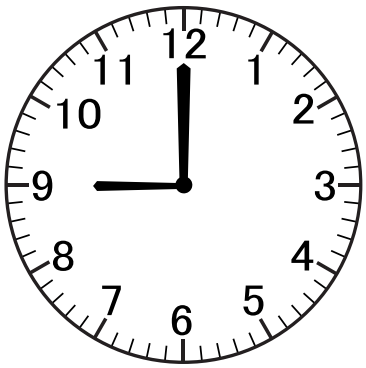

:

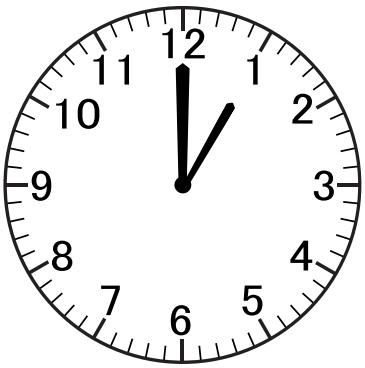

:

WHAT`S THE TIME?

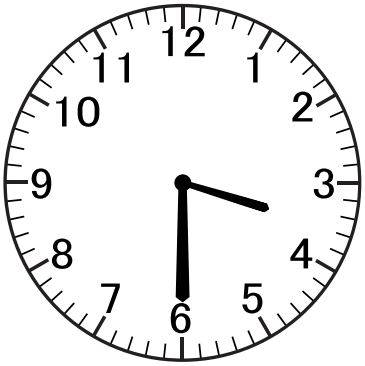

Write the time shown on the analog clocks:

:

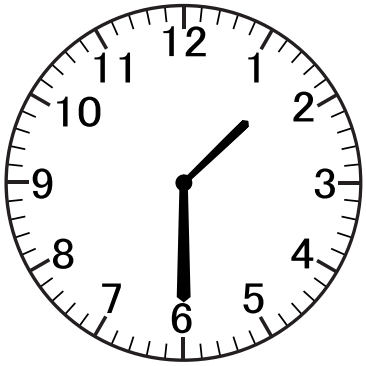

:

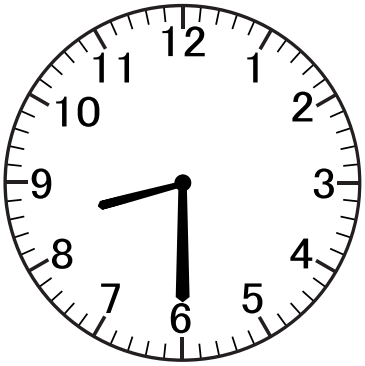

:

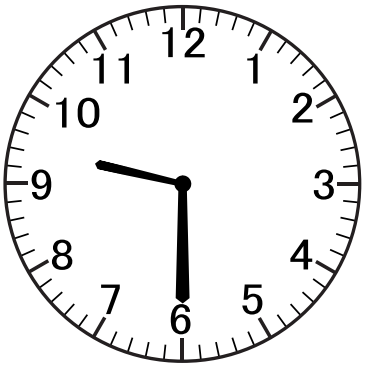

:

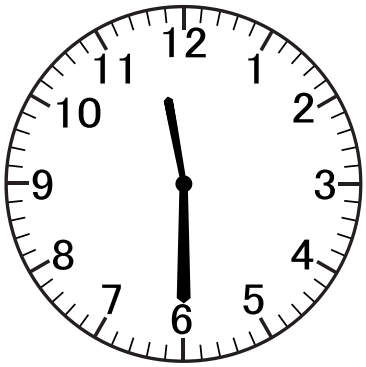

:

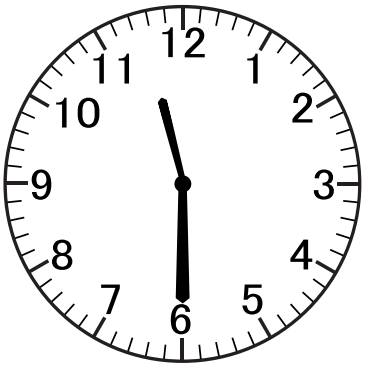

:

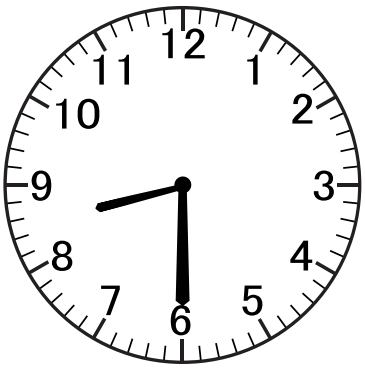

:

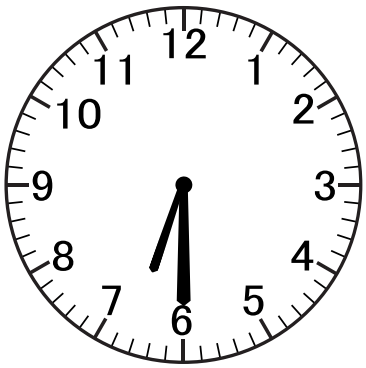

:

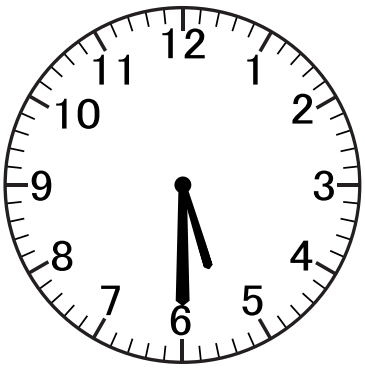

:

WHAT`S THE TIME?

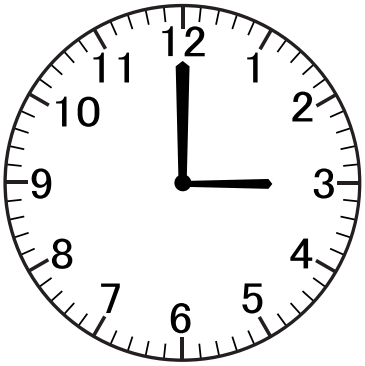

Write the time shown on the analog clocks:

:

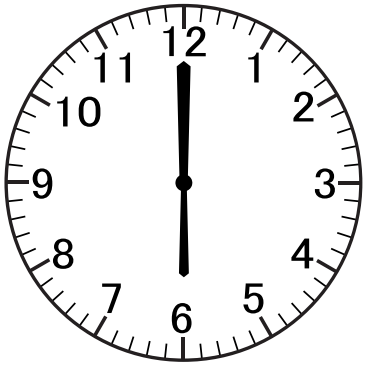

:

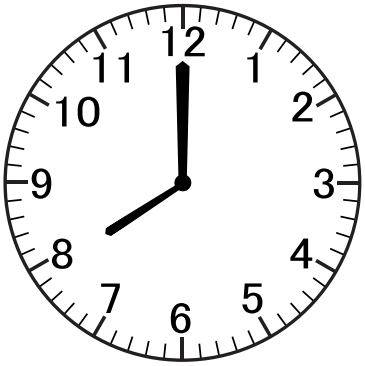

:

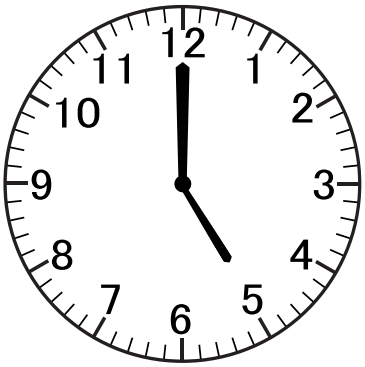

:

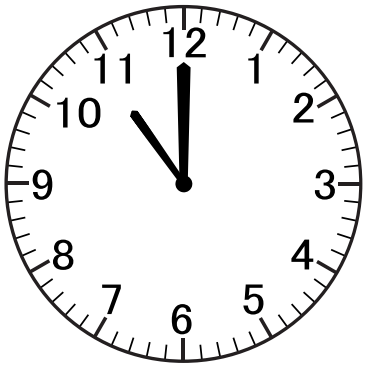

:

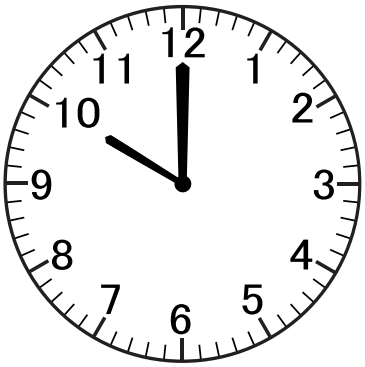

:

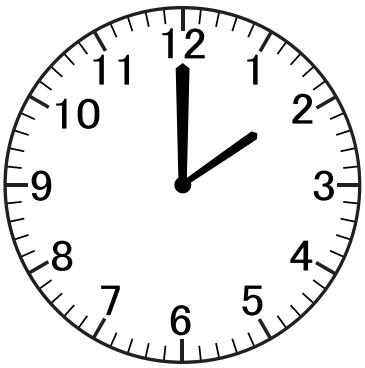

:

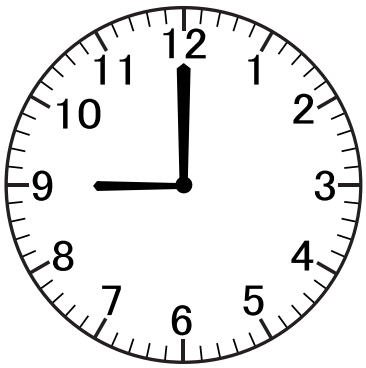

:

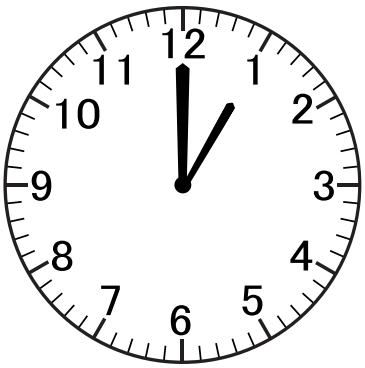

:

WHAT`S THE TIME?

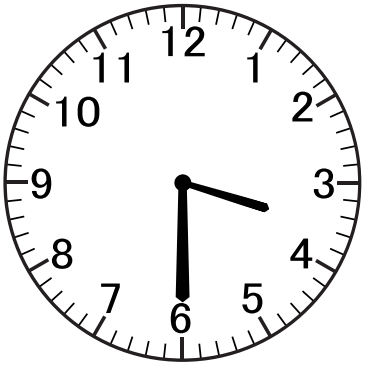

Write the time shown on the analog clocks:

:

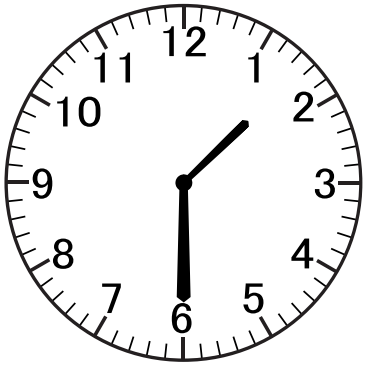

:

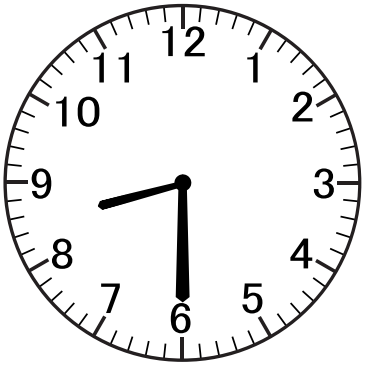

:

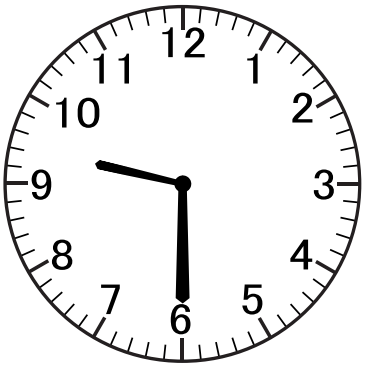

:

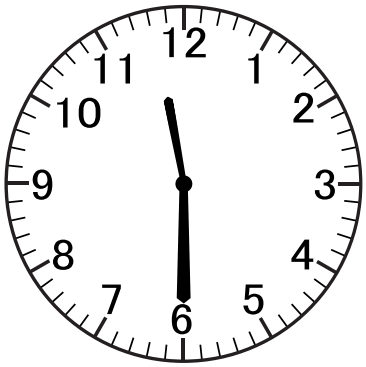

:

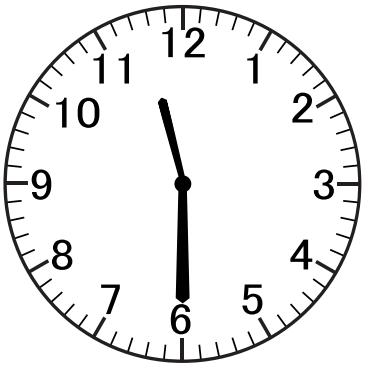

:

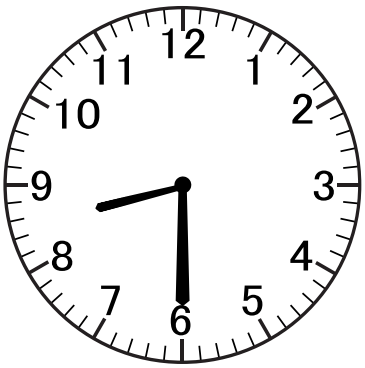

:

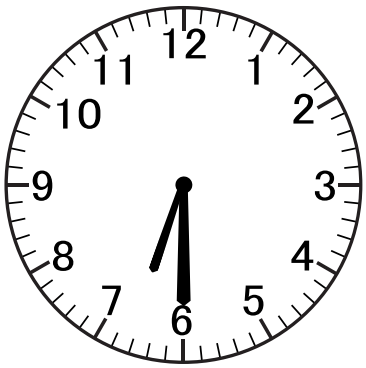

:

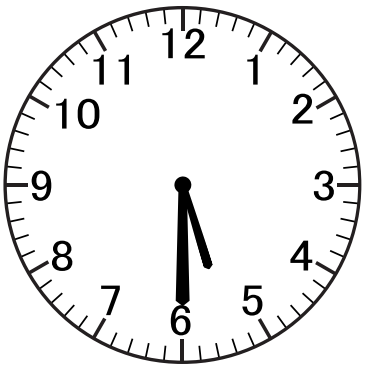

:

Hands of a Clock

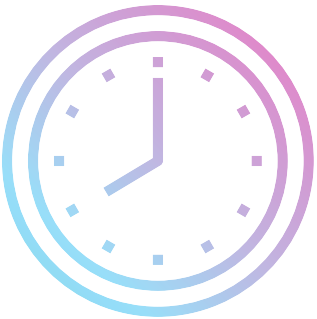

Draw the hour and minute hand on the clock to show the given time.

4:00

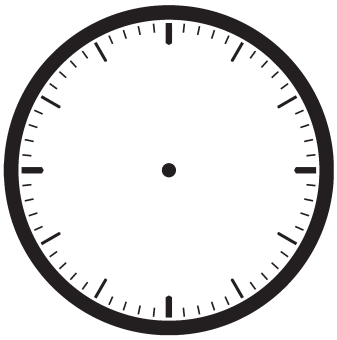

7:00

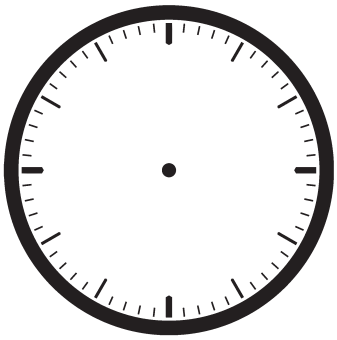

11:00

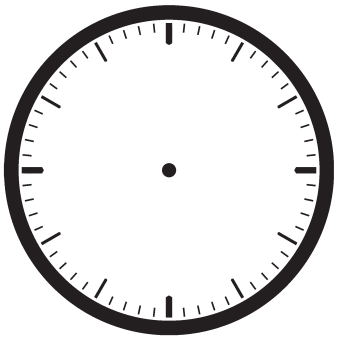

2:30

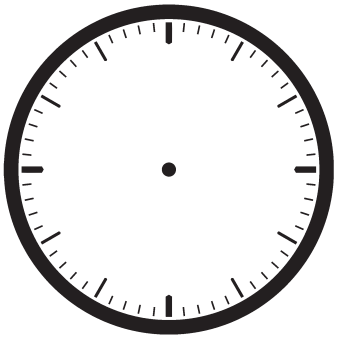

10:30

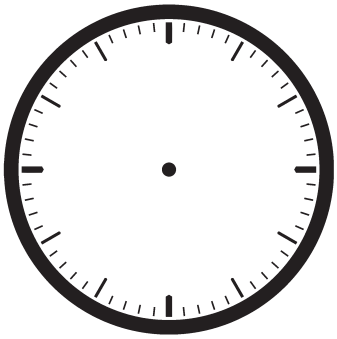

12:30

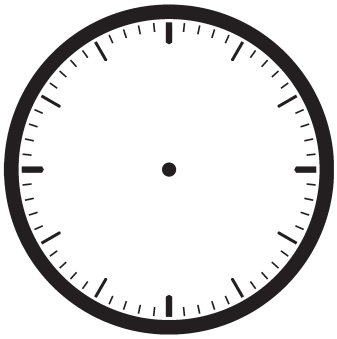

1:15

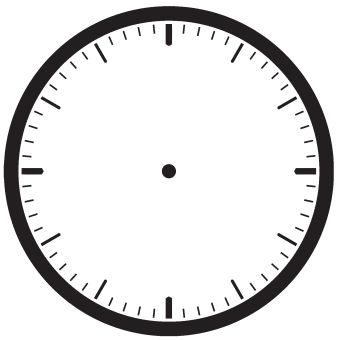

6:15

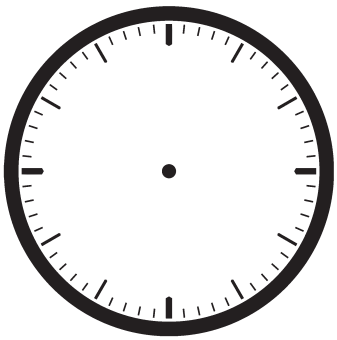

5:15

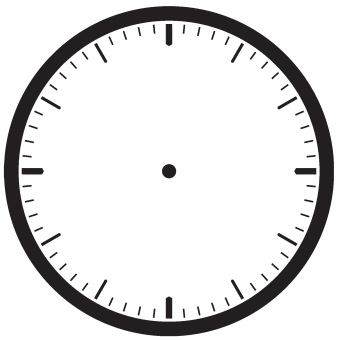

Name _____ 1

WHAT TIME IS IT?

Write the time shown below each analog clock.

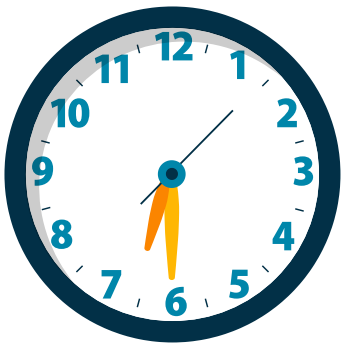

:

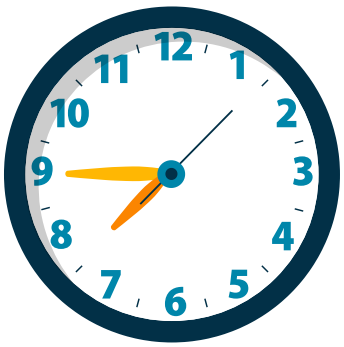

:

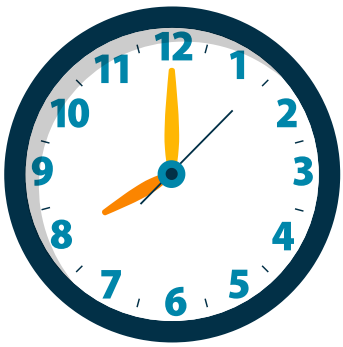

:

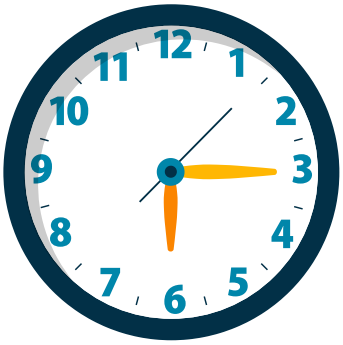

:

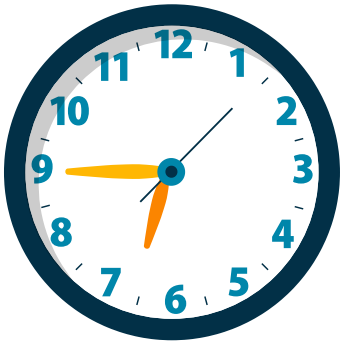

:

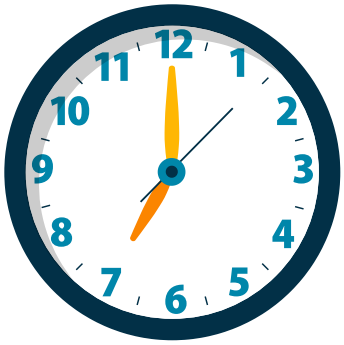

:

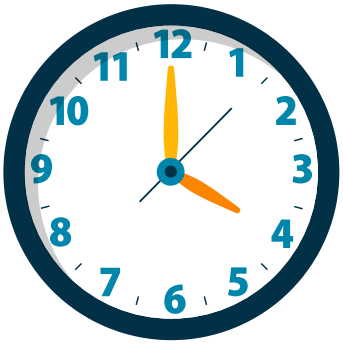

:

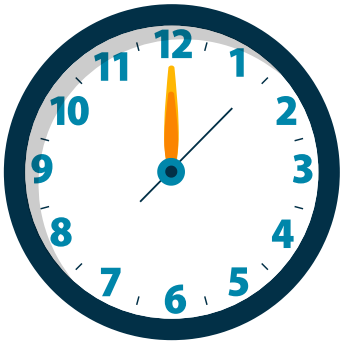

:

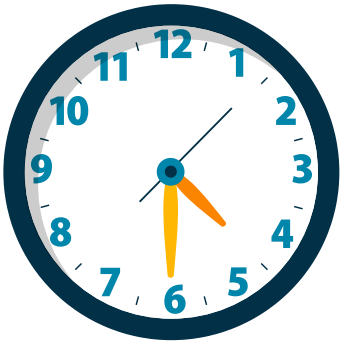

:

Name _____ 1

WHAT TIME IS IT? ANSWER KEY

Write the time shown below each analog clock.

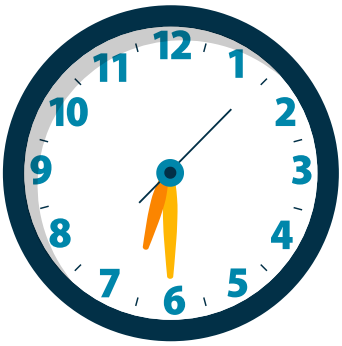

6:30

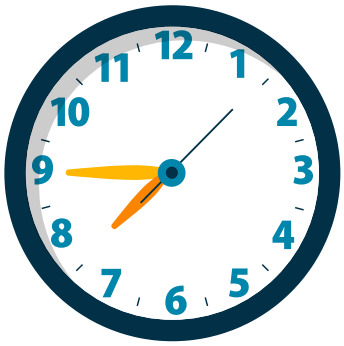

7:45

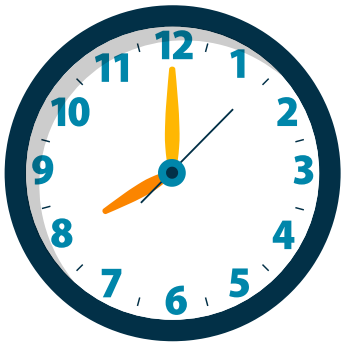

8:00

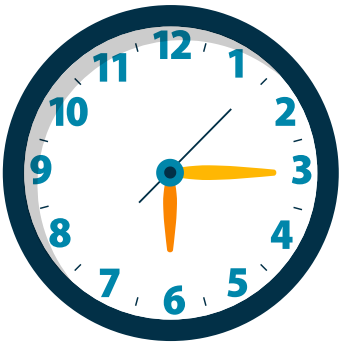

3:30

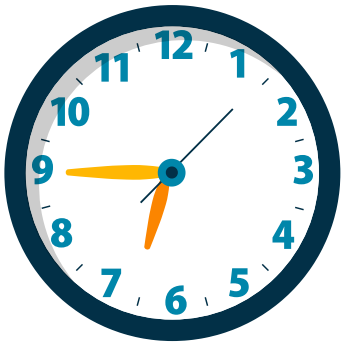

6:45

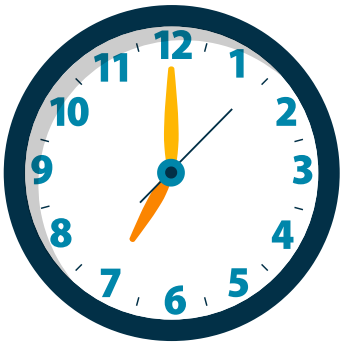

7:00

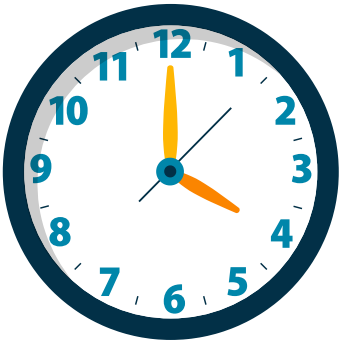

4:00

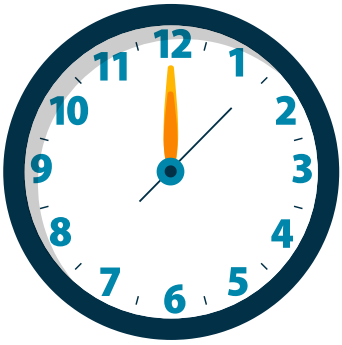

12:00

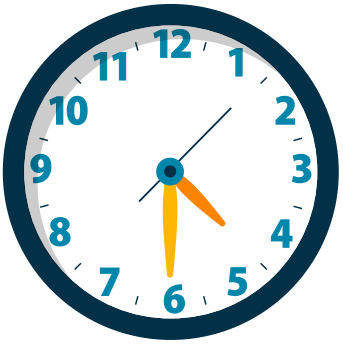

4:30