KINDERGARTEN
SUBTRACTION WORKBOOK

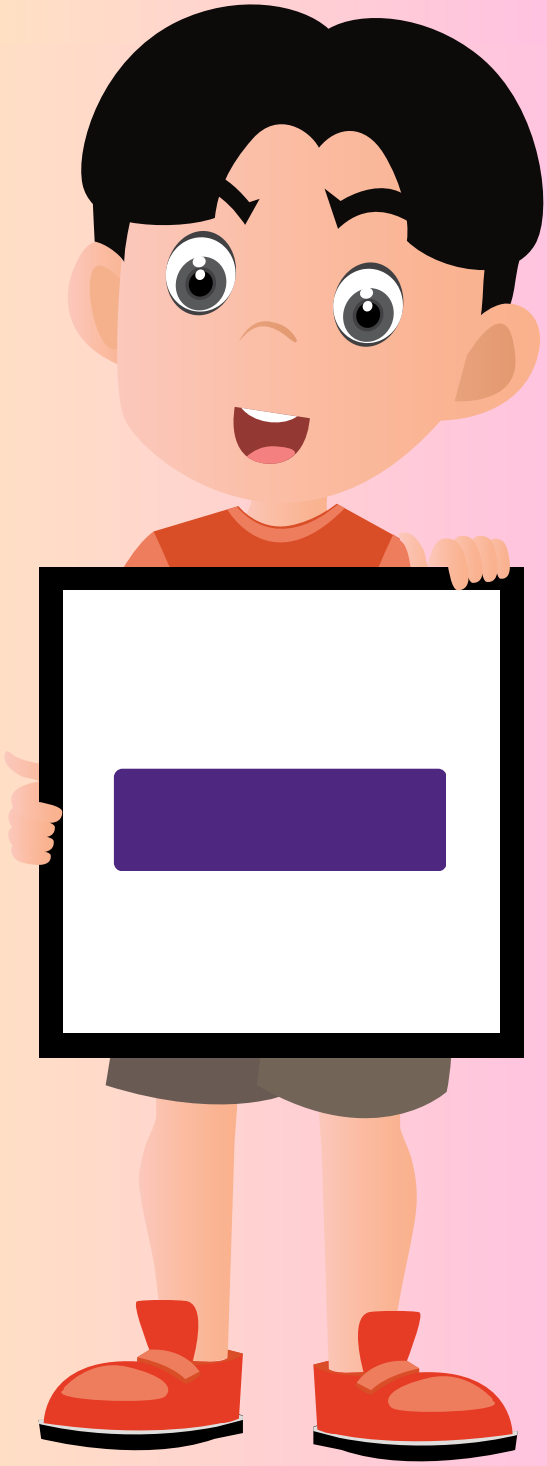

Name _____ Date _____

SUBTRACTION

Subtract and write the correct answer in the box.

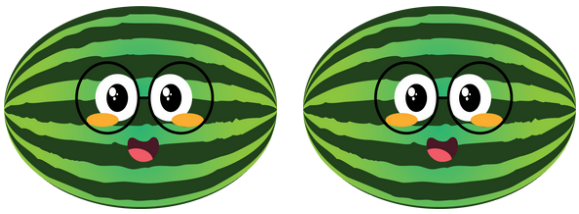	2-1 =
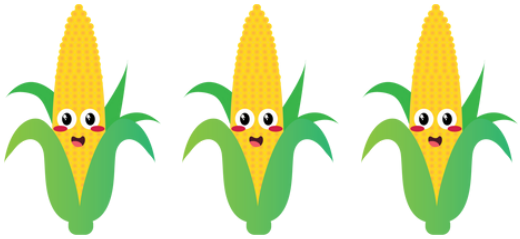	3-1 =
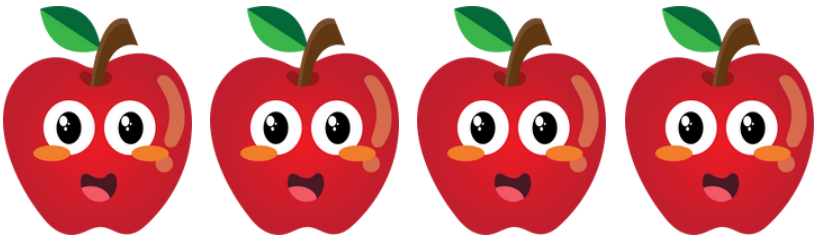	4-3 =
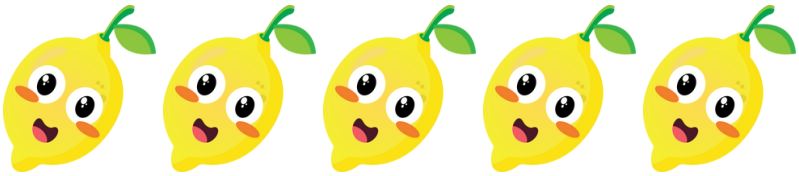	5-1 =
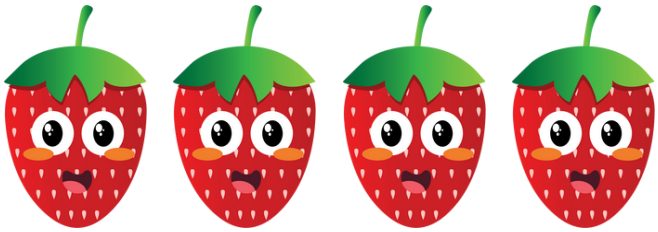	4-2 =

EDITABLE
WORKSHEET.COM

Name _____ Date _____

SUBTRACTION

Subtract and write the correct answer in the box.

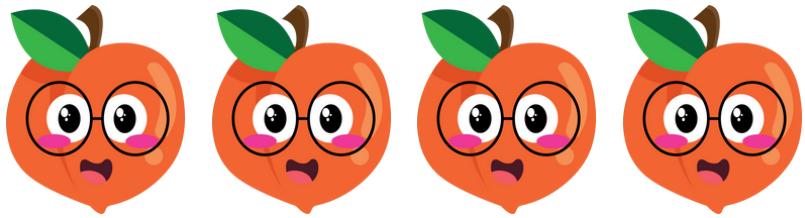	4-1 =
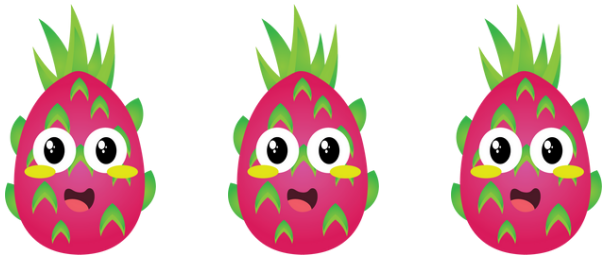	3-3 =
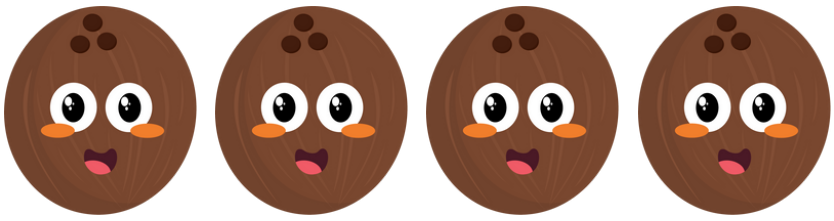	4-2 =
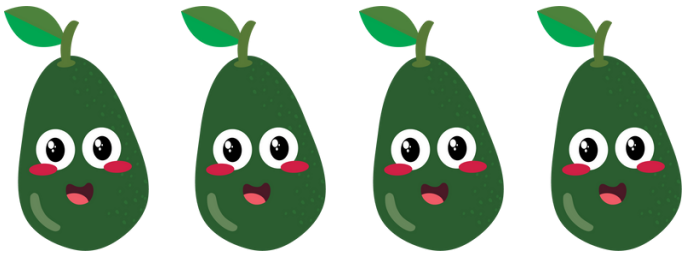	4-3 =
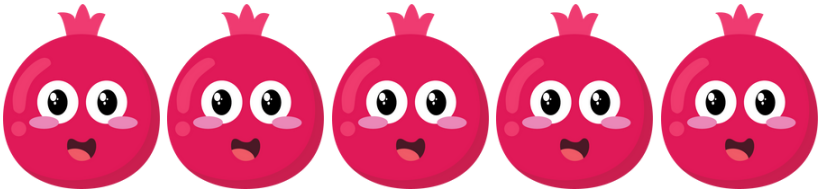	5-3 =

EDITABLE
WORKSHEET.COM

Name _____ Date _____

SUBTRACTION

Subtract and write the correct answer in the box.

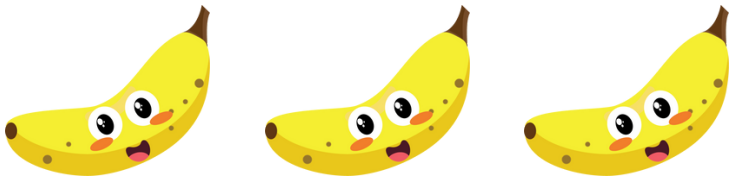	3-2 =
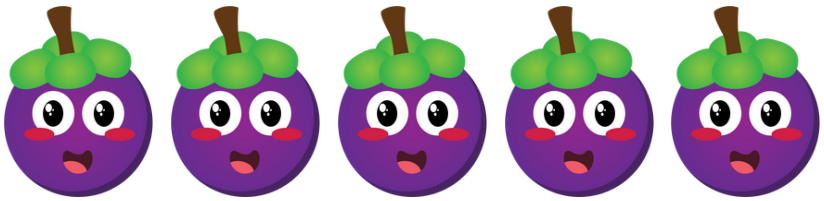	5-2 =
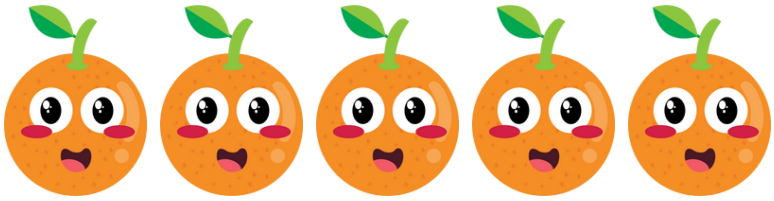	5-3 =
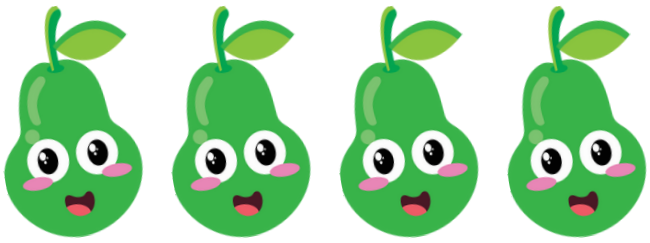	4-4 =
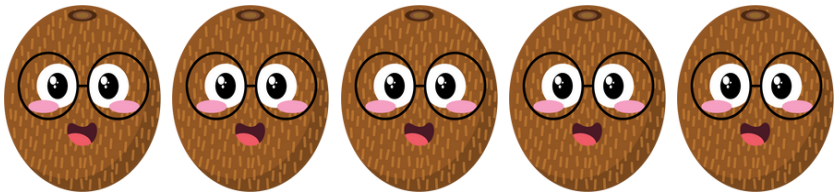	5-5 =

EDITABLE
WORKSHEET.COM

Name _____ Date _____

SUBTRACTION

Subtract and write the correct answer in the box.

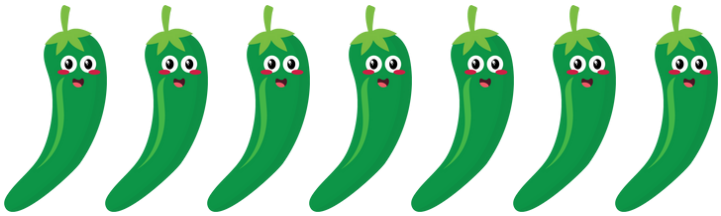	7-2 =
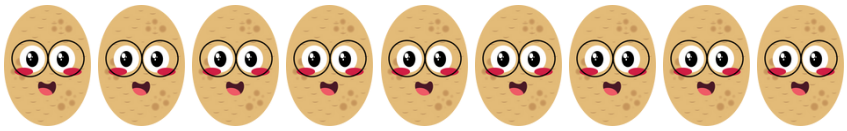	9-4 =
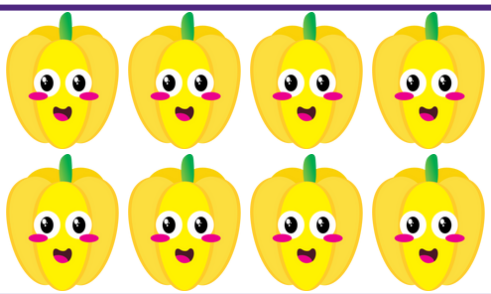	8-3 =
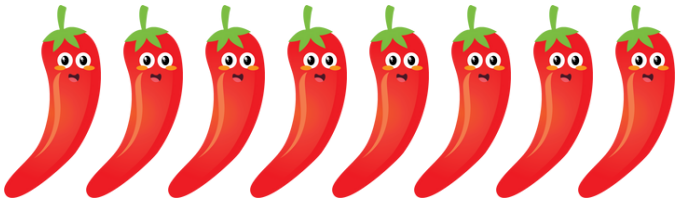	8-5 =
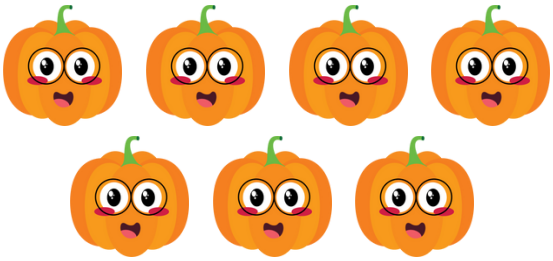	7-3 =

EDITABLE
WORKSHEET.COM

Name _____ Date _____

SUBTRACTION

Subtract and write the correct answer in the box.

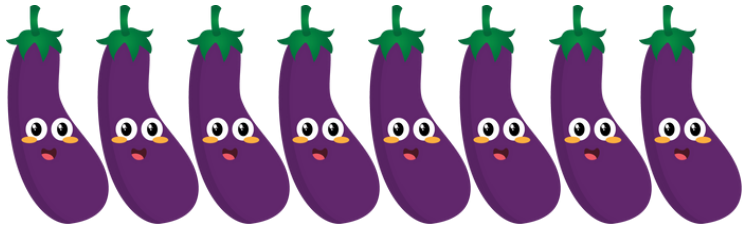	8-4 =
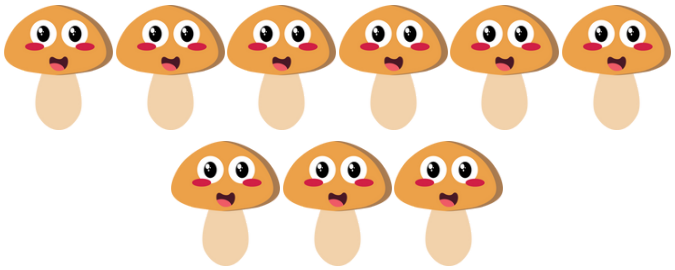	9-5 =
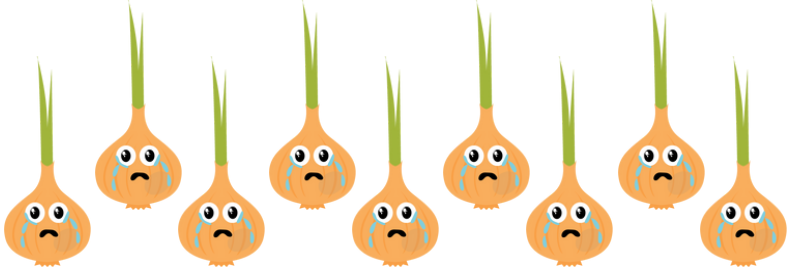	9-6 =
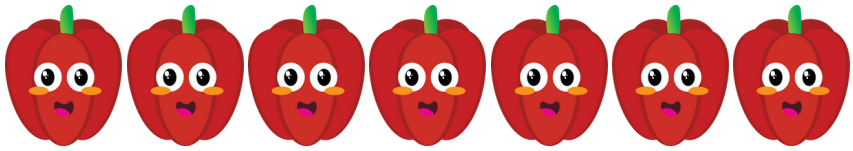	7-5 =
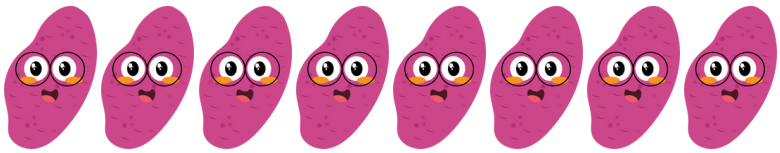	8-6 =

EDITABLE
WORKSHEET.COM

Name _____ Date _____

SUBTRACTION

Subtract and write the correct answer in the box.

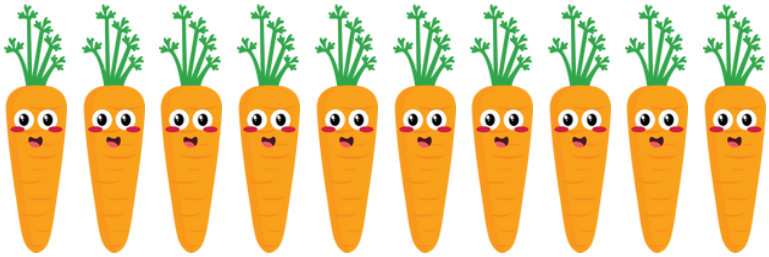	10-8 =
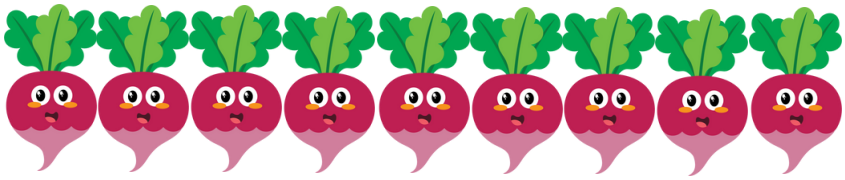	9-7 =
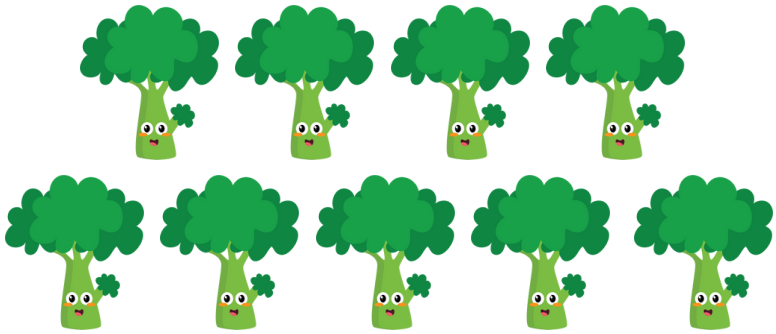	9-4 =
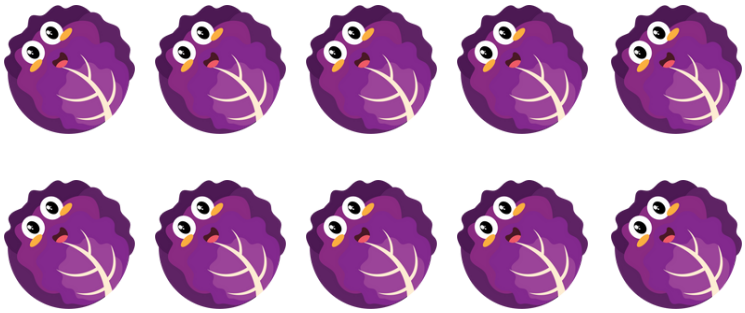	10-6 =

EDITABLE WORKSHEET.COM

Name _____ Date _____

SUBTRACTION

Subtract and write the correct answer in the box.

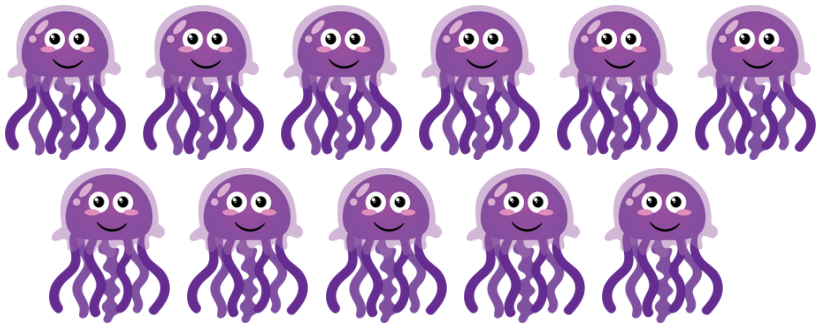	11-7 =
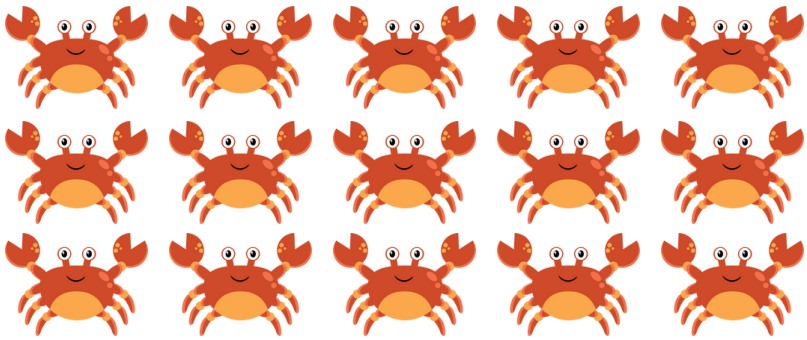	15-6 =
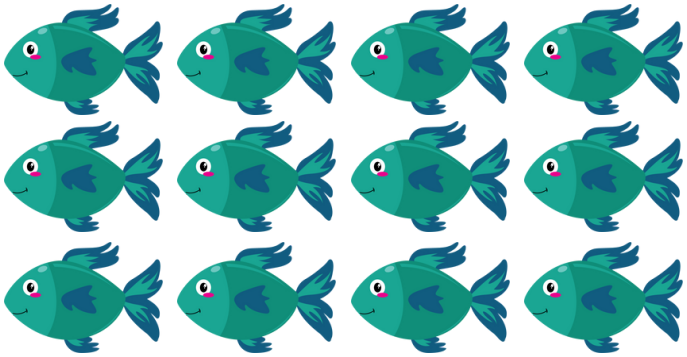	12-6 =
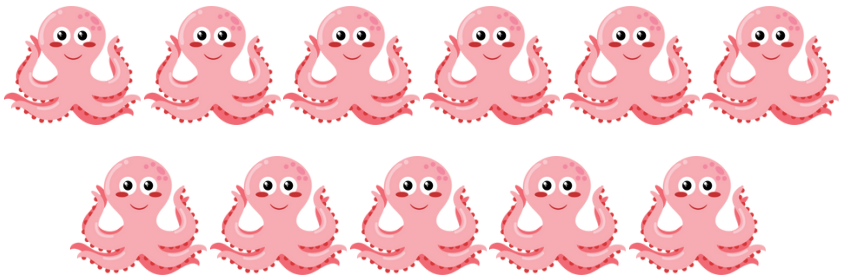	11-5 =

EDITABLE
WORKSHEET.COM

Name _____ Date _____

SUBTRACTION

Subtract and write the correct answer in the box.

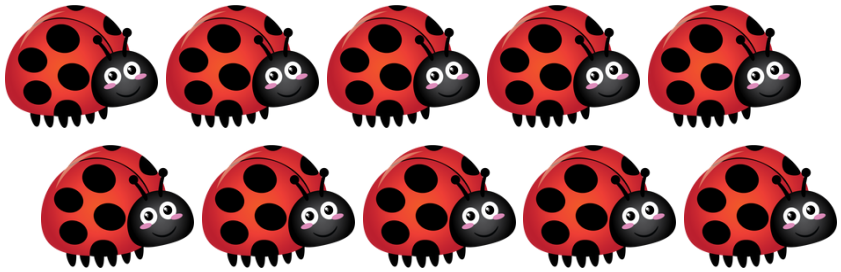	10-3 =
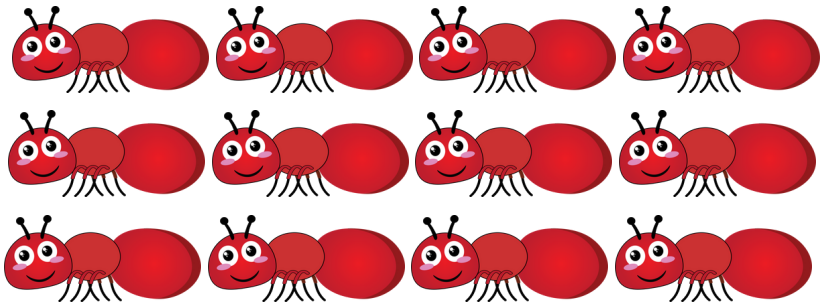	12-6 =
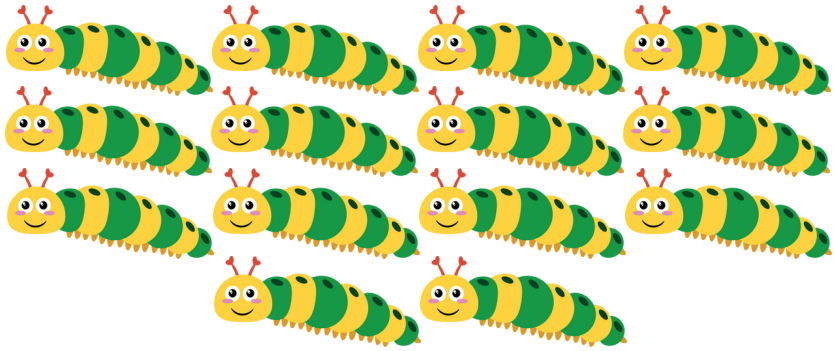	14-2 =
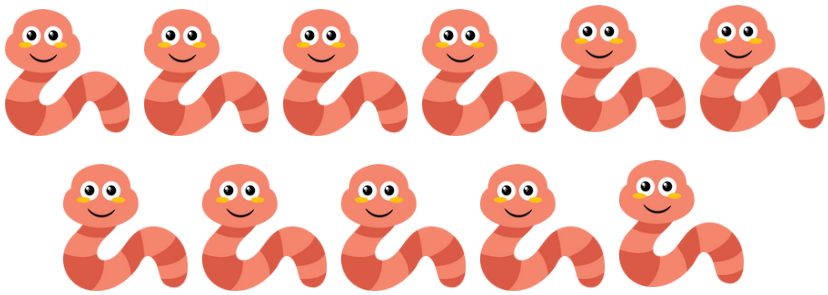	11-7 =

EDITABLE
WORKSHEET.COM

Name _____ Date _____

SUBTRACTION

Subtract and write the correct answer in the box.

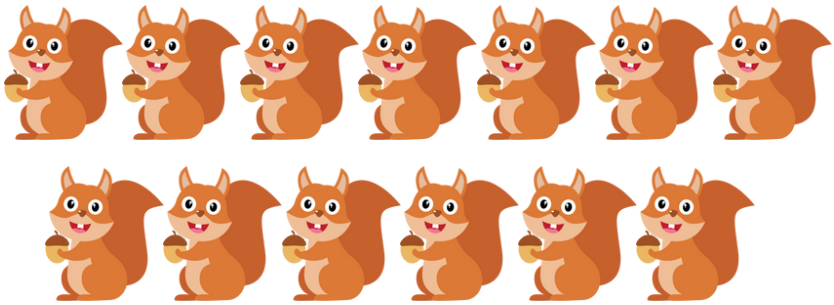	13-8 =
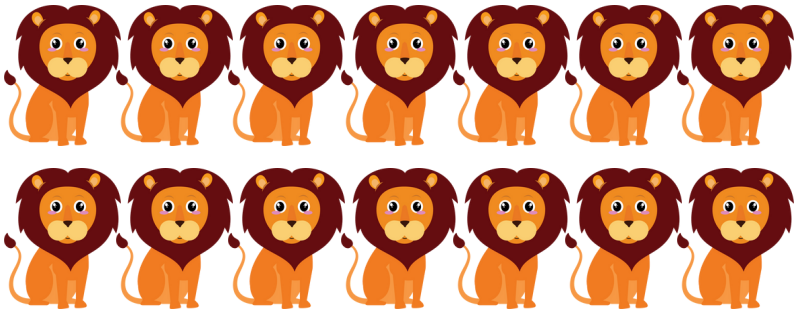	14-7 =
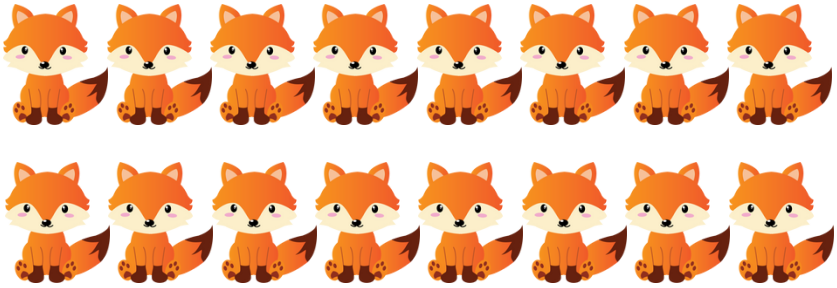	16-6 =
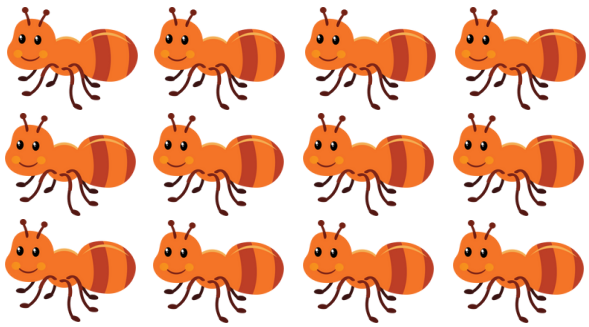	12-3 =

EDITABLE
WORKSHEET.COM

Name _____ Date _____

SUBTRACTION

Subtract and write the correct answer in the box.

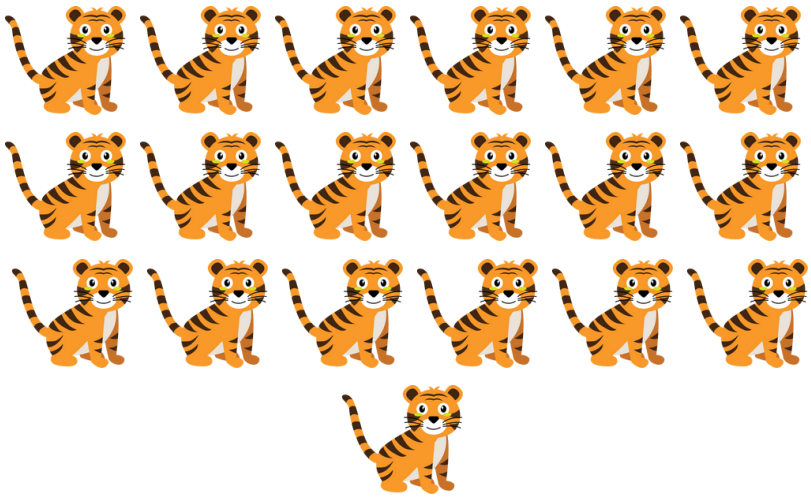	19-15 =
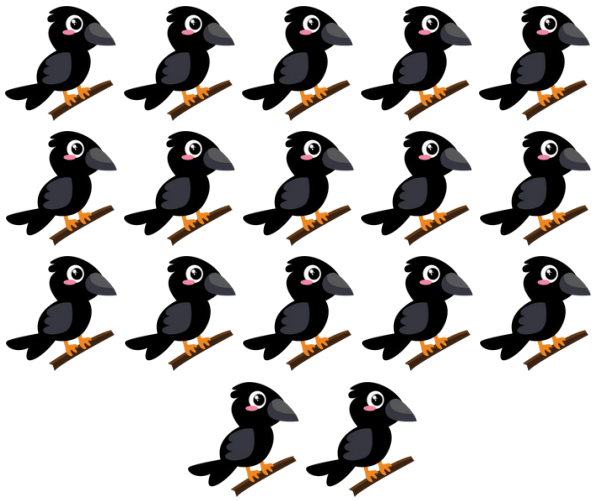	17-10 =
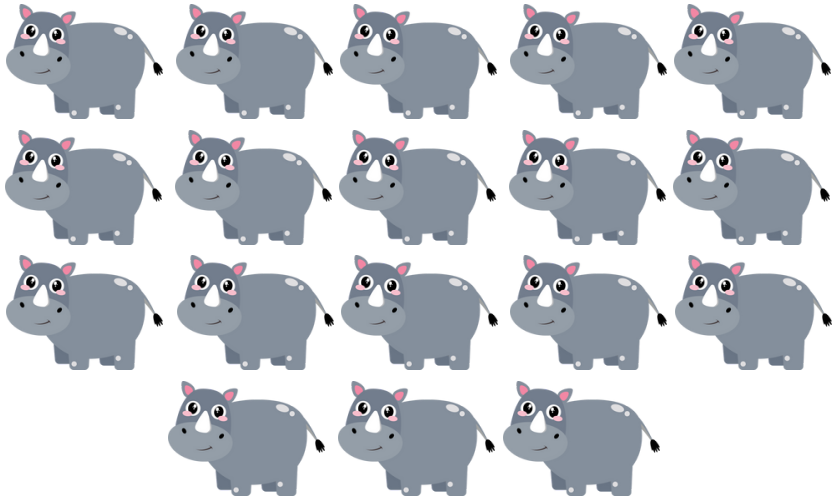	18-11 =

EDITABLE
WORKSHEET.COM

Name _____ Date _____

SUBTRACTION

Subtract and write the correct answer in the box.

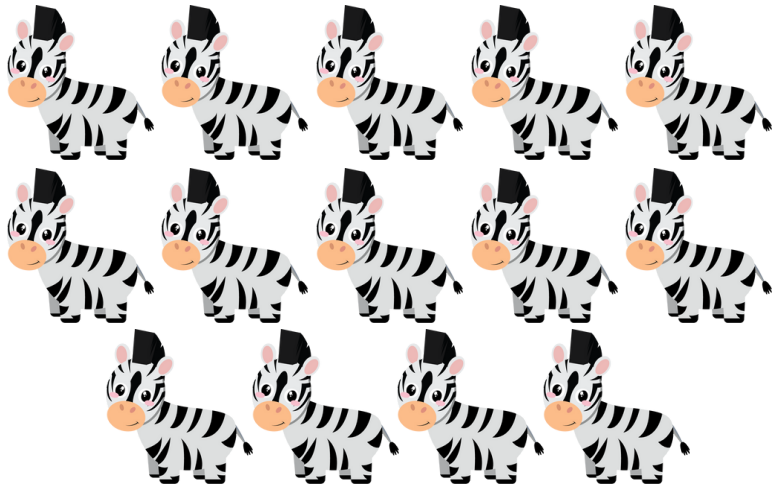	14-12 =
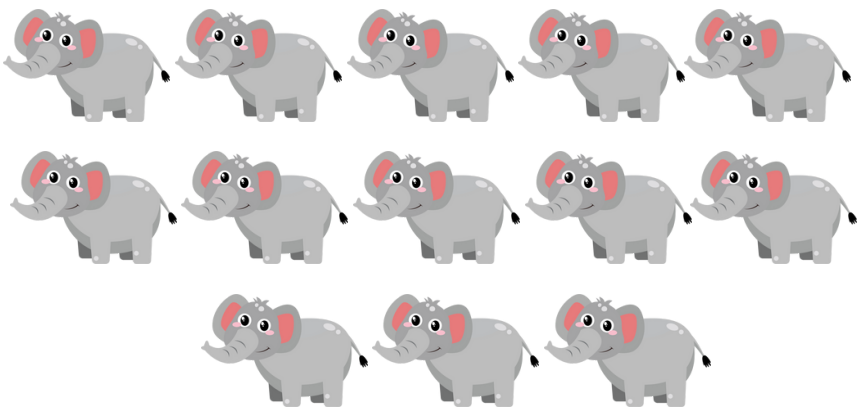	13-13 =
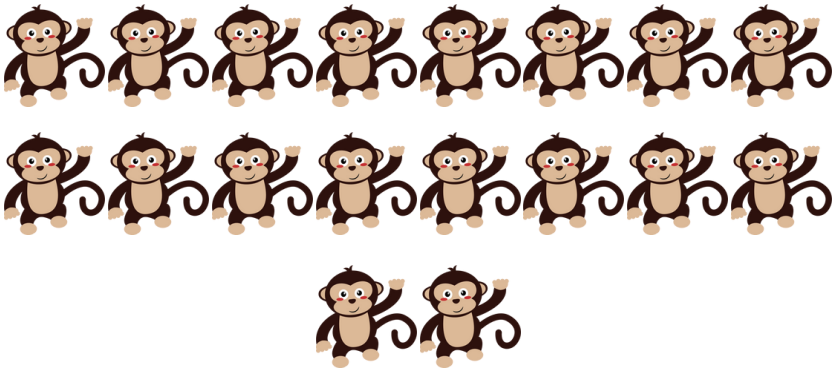	18-15 =

EDITABLE WORKSHEET.COM

Name _____ Date _____

SUBTRACTION

Subtract and write the correct answer in the box.

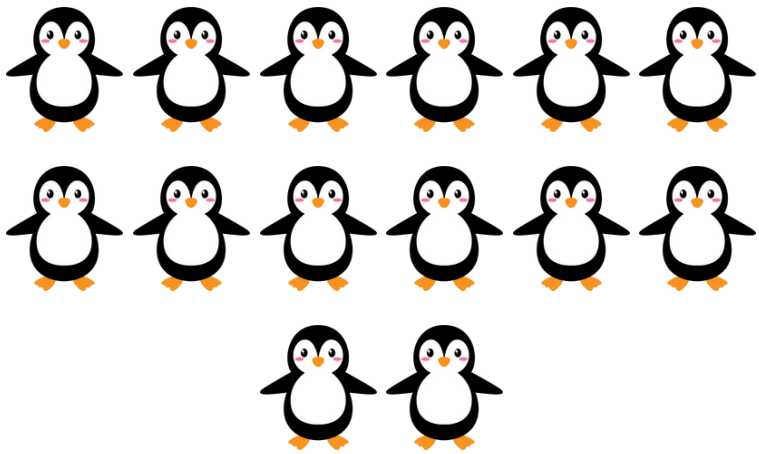	14-11 =
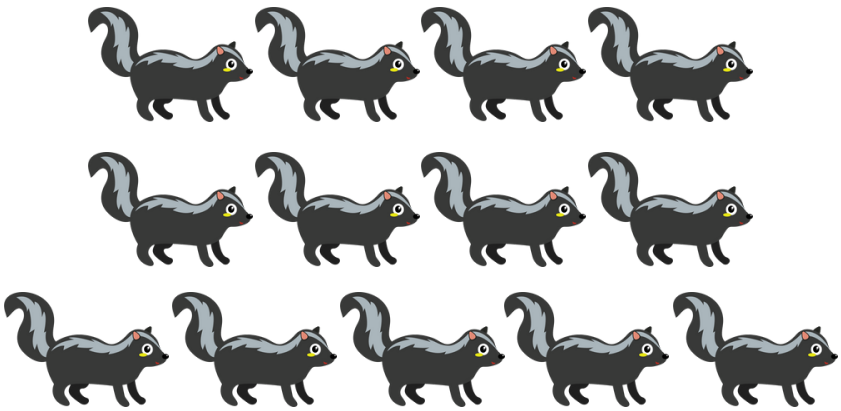	13-10 =
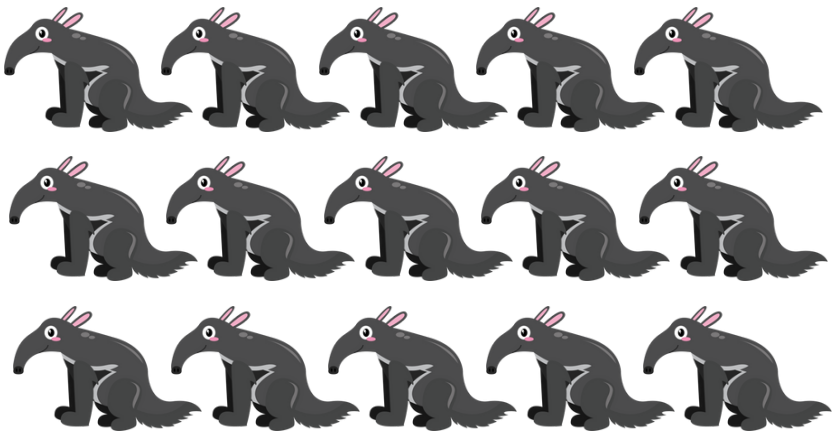	15-11 =

EDITABLE WORKSHEET.COM

Name _____ Date _____

SUBTRACTION

Subtract and write the correct answer in the box.

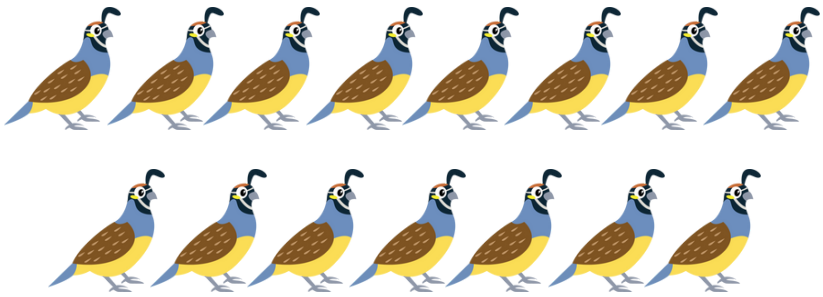	15-12 =
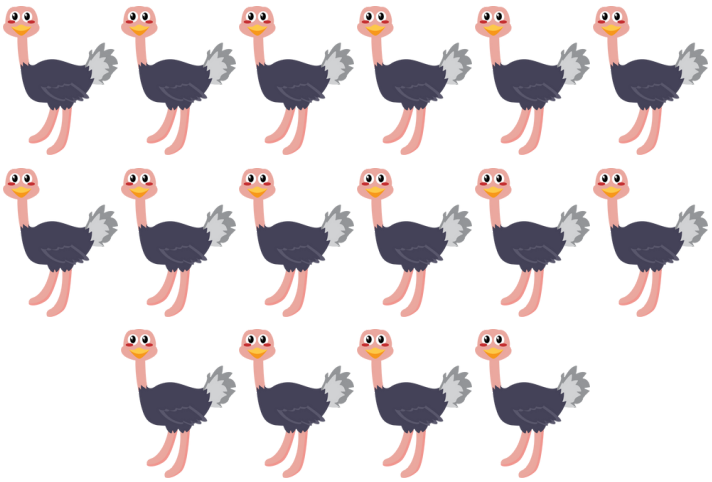	16-14 =
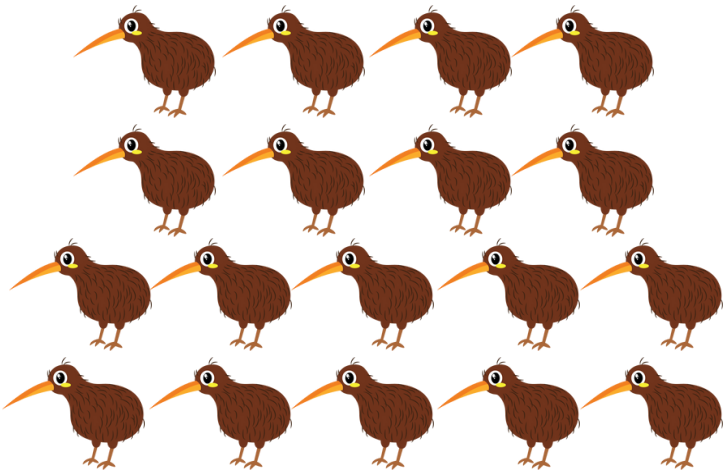	18-10 =

EDITABLE
WORKSHEET.COM

Name _____ Date _____

SUBTRACTION

Subtract and write the correct answer in the box.

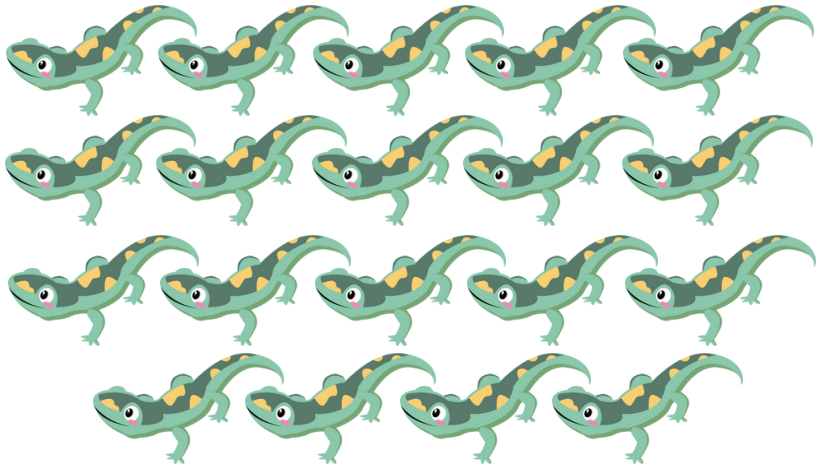	19-11 =
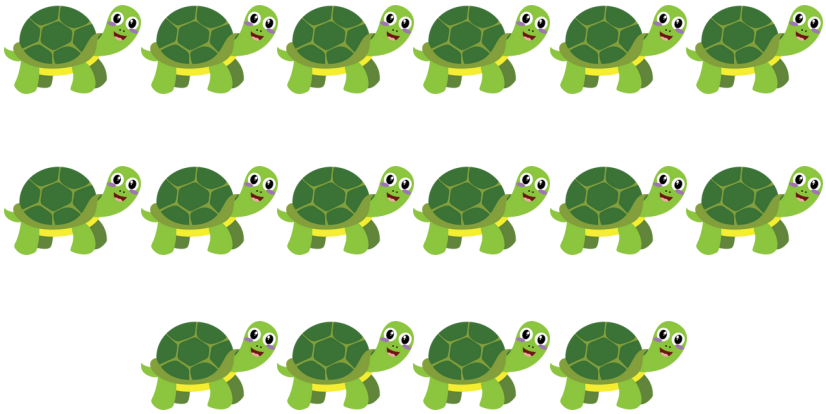	16-14 =
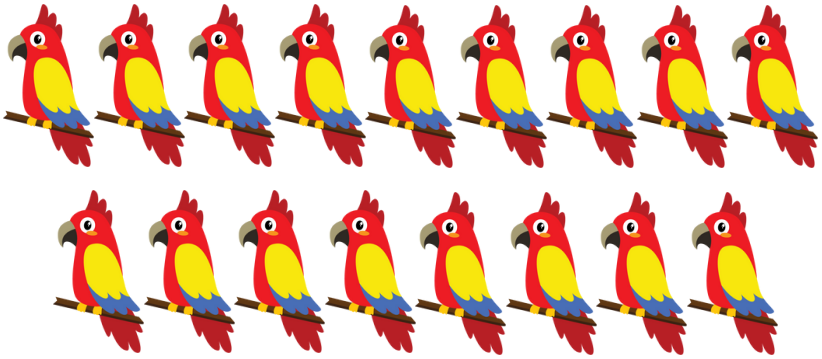	17-10 =

EDITABLE WORKSHEET.COM

Name _____ Date _____

SUBTRACTION

Subtract and write the correct answer in the box.

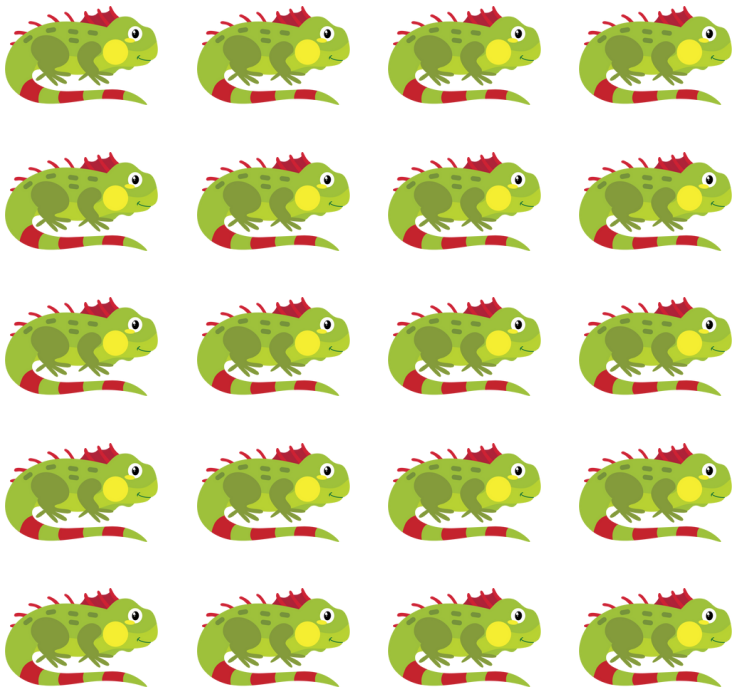

20-5 =

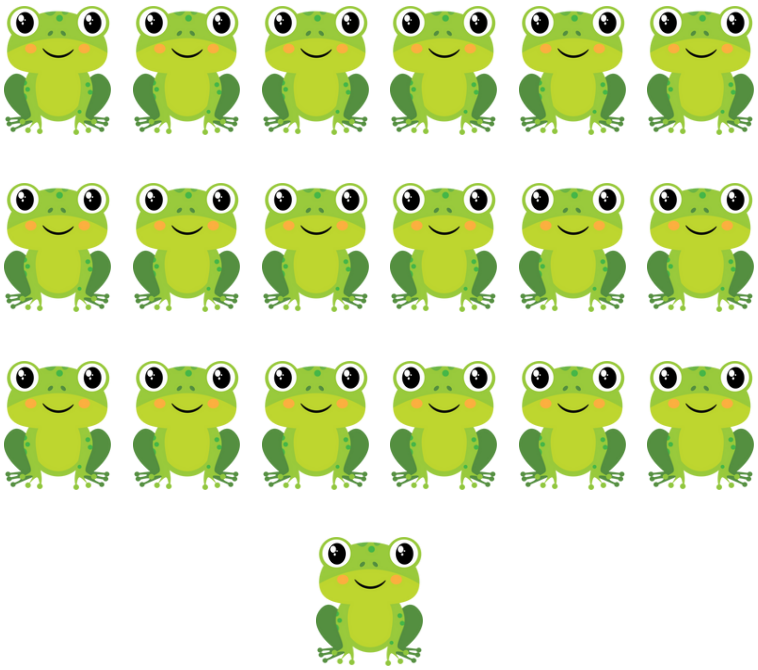

19-10 =

EDITABLE
WORKSHEET.COM

Name _____ Date _____

SUBTRACTION

Subtract and write the correct answer in the box.

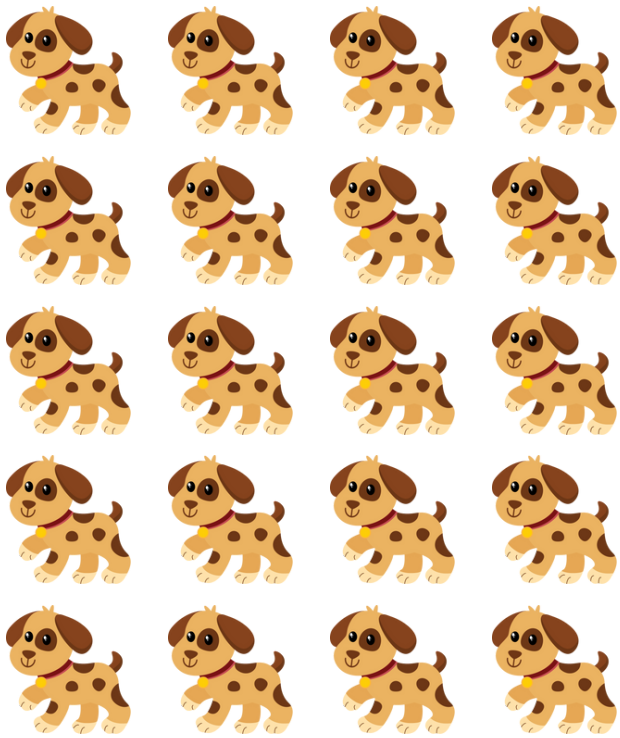	20-14 =
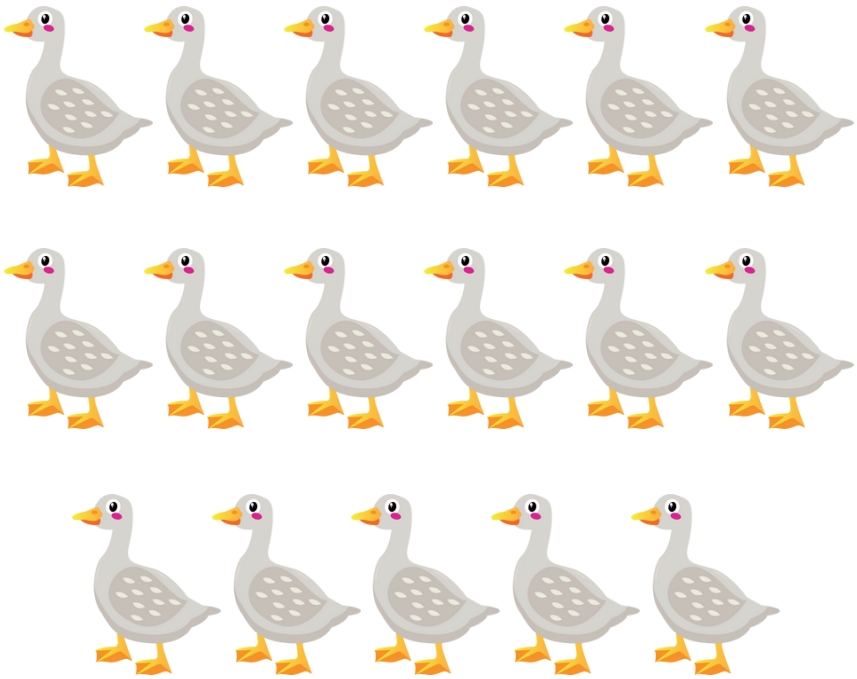	17-11 =

EDITABLE WORKSHEET.COM

Name _____ Date _____

SUBTRACTION

Subtract and write the correct answer in the box.

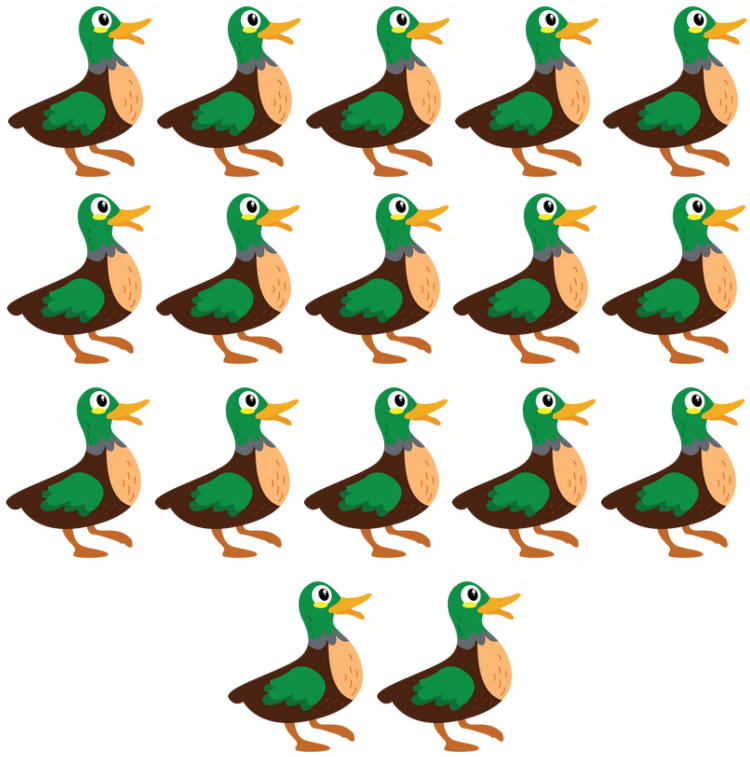	17-4 =
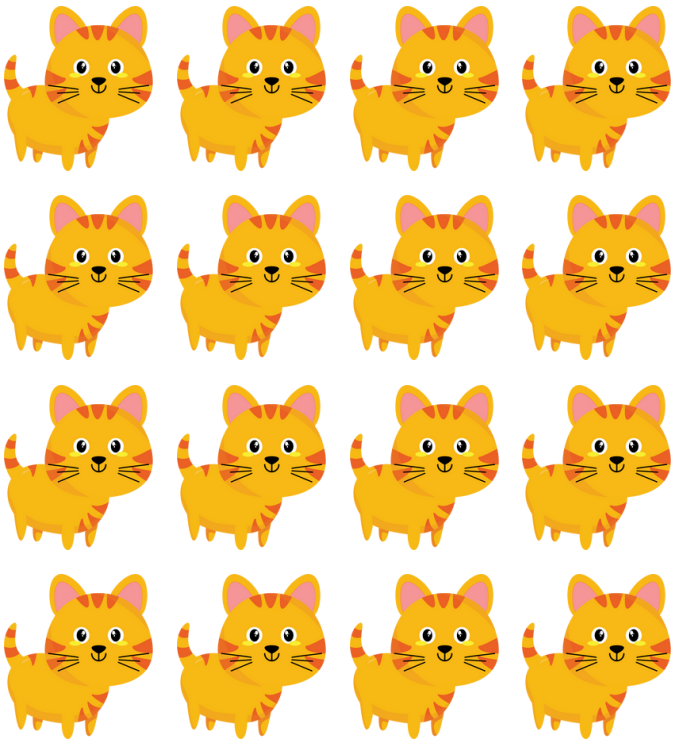	16-9 =

EDITABLE WORKSHEET.COM

Name _____ Date _____

SUBTRACTION

Subtract and write the correct answer in the box.

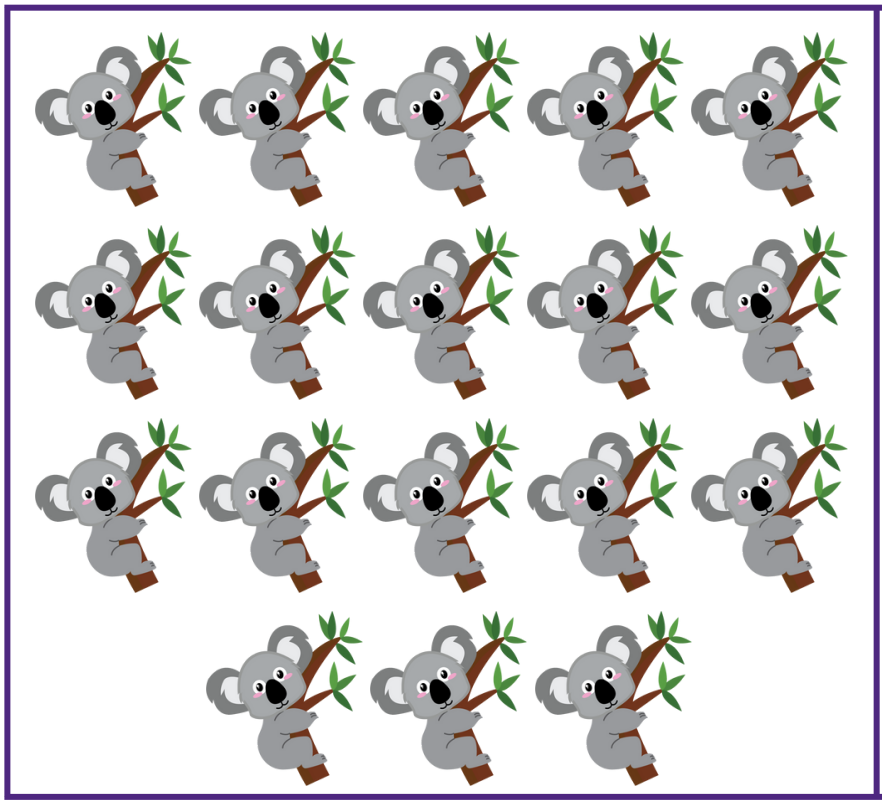

18-8 =

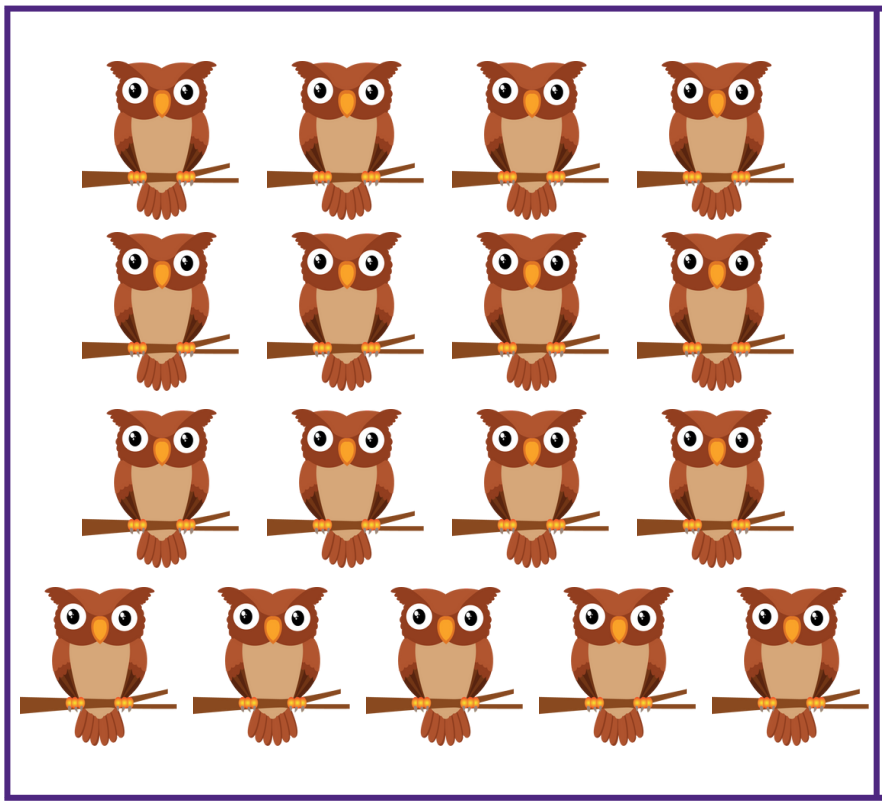

17-13 =

EDITABLE
WORKSHEET.COM

Name _____ Date _____

SUBTRACTION

Subtract and write the correct answer in the box.

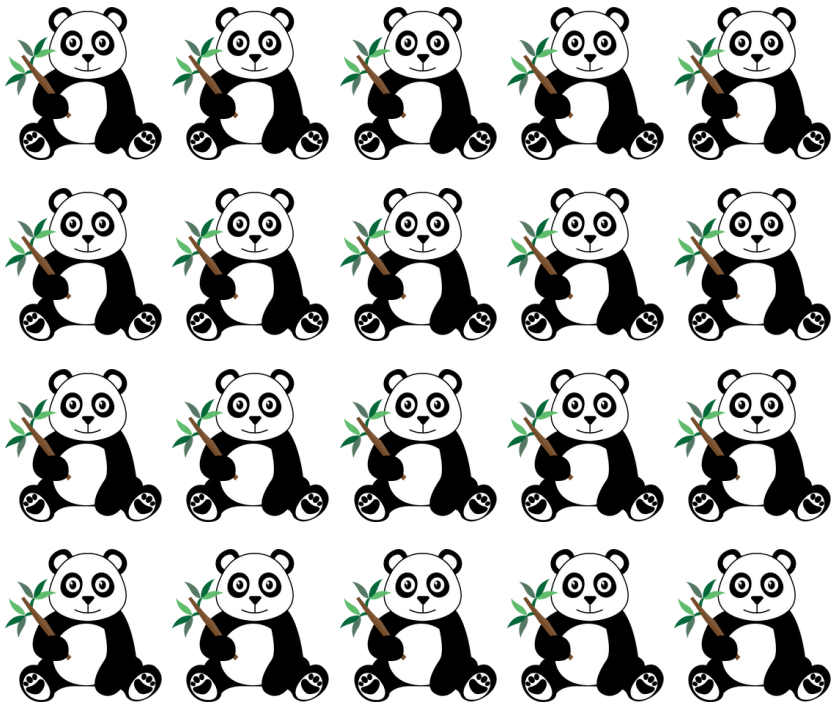

20-5 =

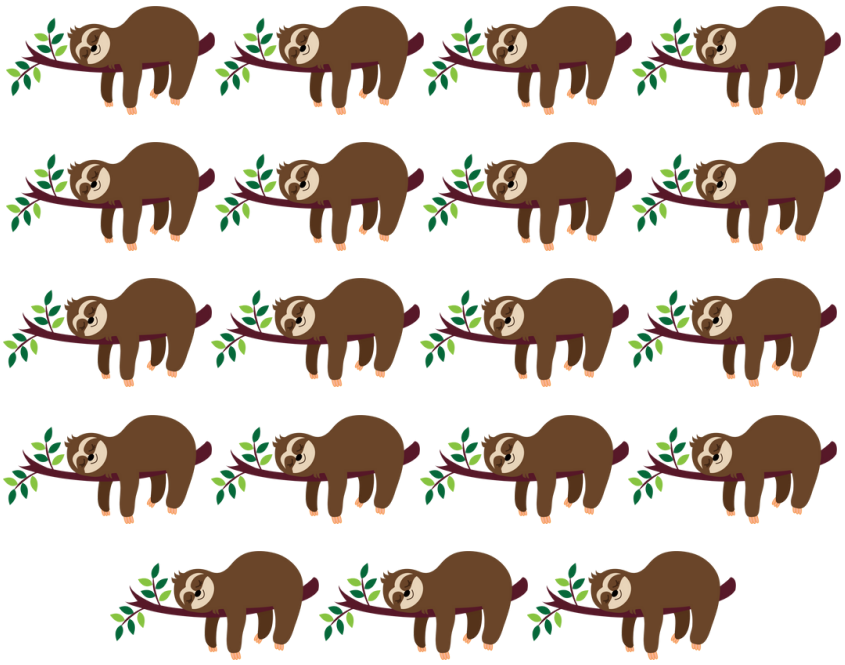

19-10 =

EDITABLE WORKSHEET.COM